Make tally charts

1 Draw tally marks to represent each number.

a) 5 ~~||||~~

b) 10 ~~||||~~ ~~||||~~

c) 4 ||||

d) 16 ~~||||~~ ~~||||~~ ~~||||~~ |

2

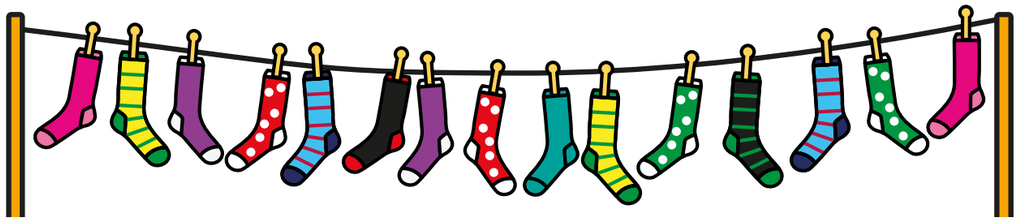

There are some socks on a washing line.

The socks are spotty, stripy or plain.

Complete the tally chart.

Sock	Tally
spotty	||||
stripy	~~||||~~
plain	~~||||~~	

3

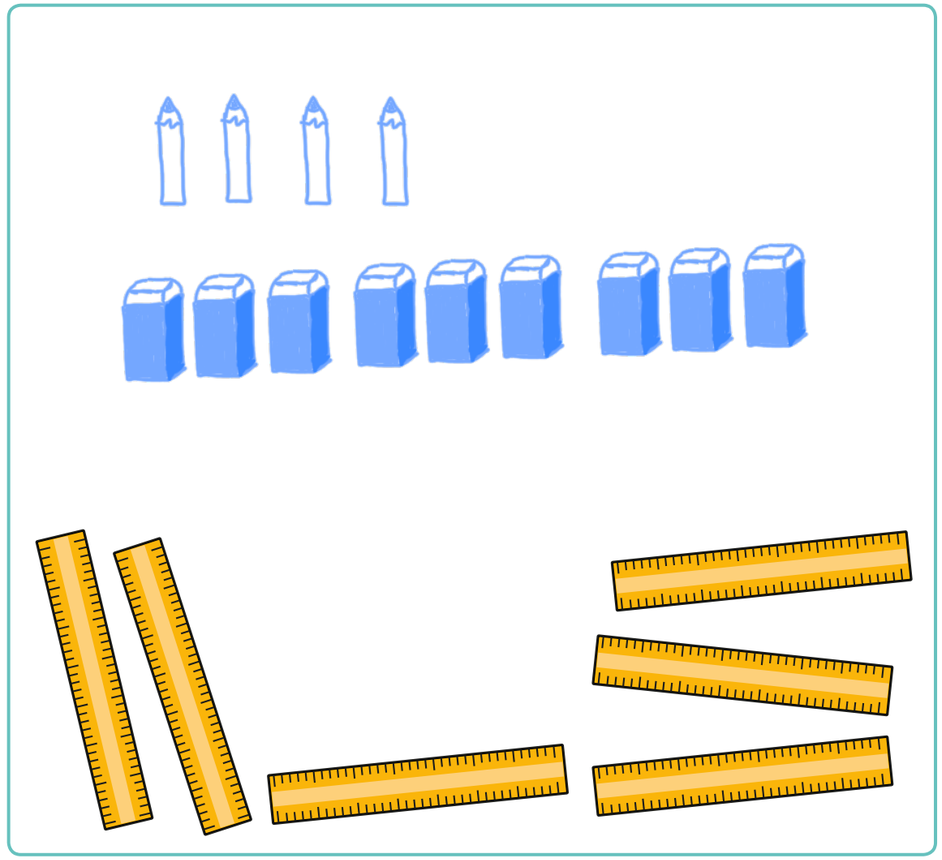

Class 2 tally the number of pencils, rubbers and rulers they have.

Item	Tally
pencils	||||
rubbers	~~||||~~ ||||
rulers	~~||||~~	

Draw the items. The rulers have been drawn for you.

© White Rose Maths 2019

4

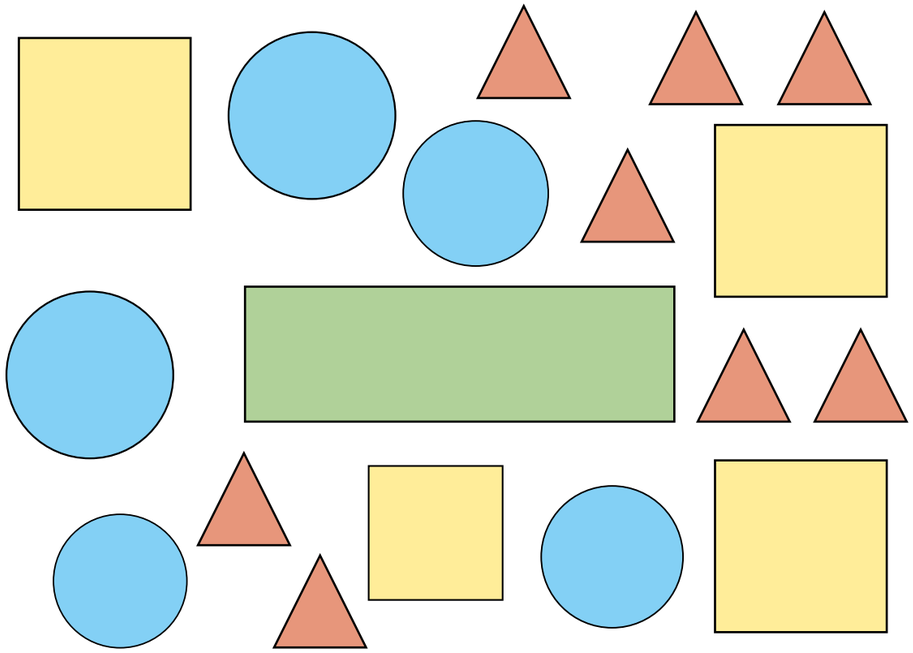

Here are some shapes.

a) Complete the tally chart to show how many of each shape there are.

Shape	Tally	Total
Square	IIII	4
Rectangle	I	1
Circle	~~IIII~~	5
Triangle	~~IIII~~ III	8

b) How did you do the tallying?
Compare with a partner.

5 Whitney, Teddy and Jack tally how many jumps they can do in a minute.

Jumps	Tally	Total
Whitney	~~IIII~~ I	
Teddy	IIIIIIII	
Jack	IIII	

a)

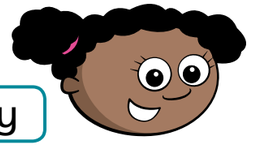

Whitney

My total is 11

Do you agree with Whitney? No

Explain your reasons.

b) How could Teddy's tallying be improved?

~~IIII~~ III

6 Make a tally chart for a topic of your choice.

Compare answers with a partner.

© White Rose Maths 2019