Percentage Colouring

I can recognise and write percentages.

What percentage of each grid is coloured in?

1. 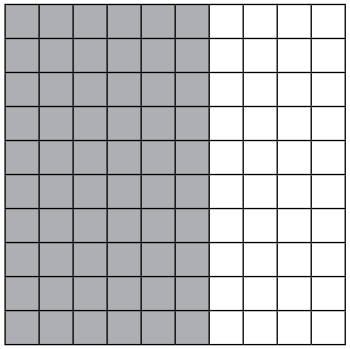

_____

2. 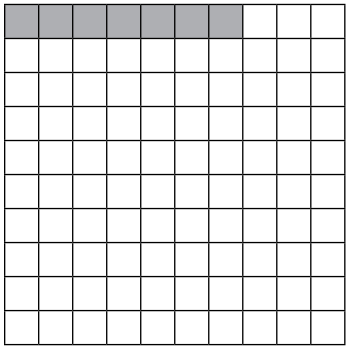

_____

3. 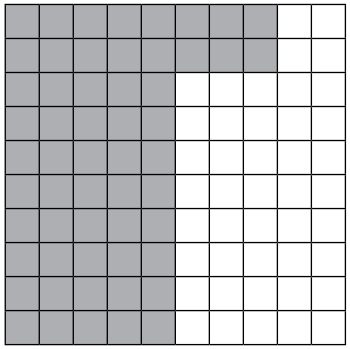

_____

4. 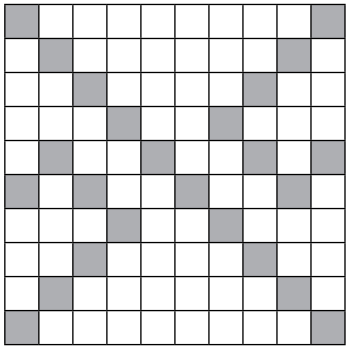

_____

5. 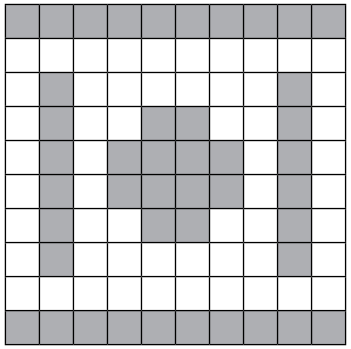

_____

Colour in the squares to represent the percentages shown.

6. 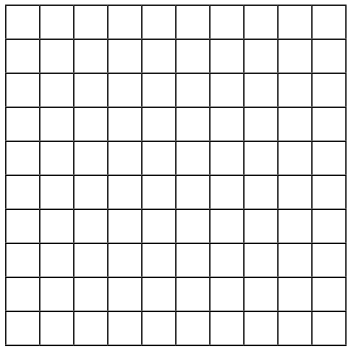

30%

7. 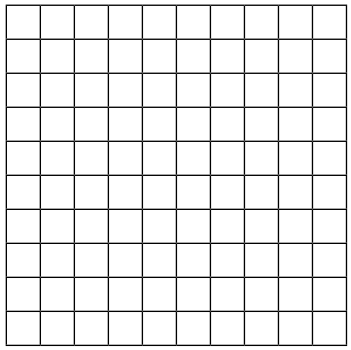

19%

8. 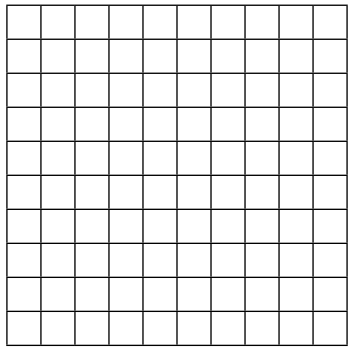

72%

9. 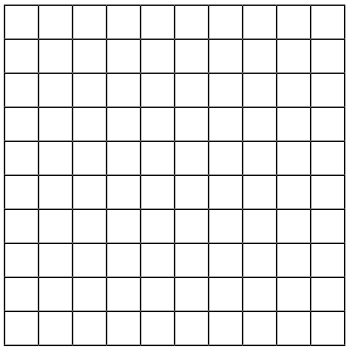

6%

10. 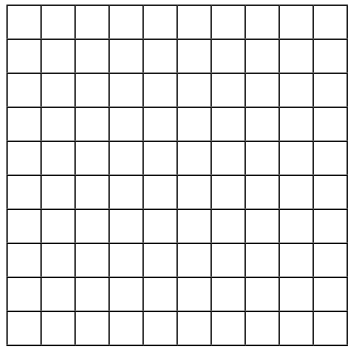

91%

Percentage Colouring **Answers**

I can recognise and write percentages.

What percentage of each grid is coloured in?

1.

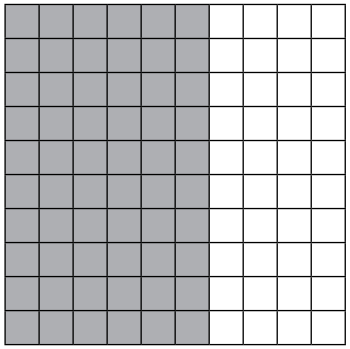

60%

2.

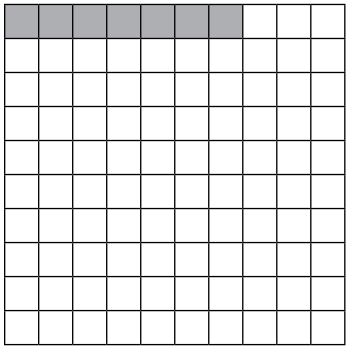

7%

3.

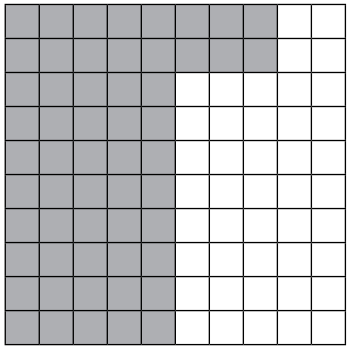

56%

4.

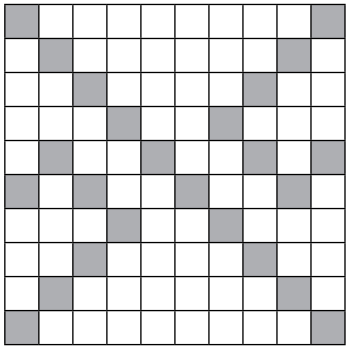

24%

5.

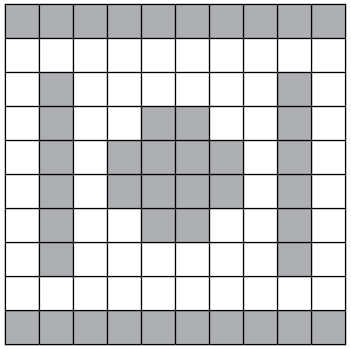

44%

Colour in the squares to represent the percentages shown.

6.

30 squares should be coloured in

7.

19 squares should be coloured in

8.

72 squares should be coloured in

9.

6 squares should be coloured in

10.

91 squares should be coloured in

Percentage Colouring

I can recognise and write percentages.

What percentage of each shape is coloured in?

1.

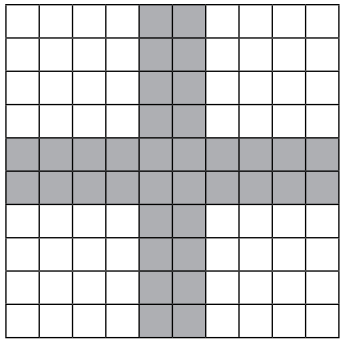

_____

2.

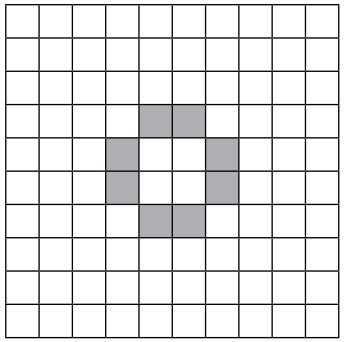

_____

3.

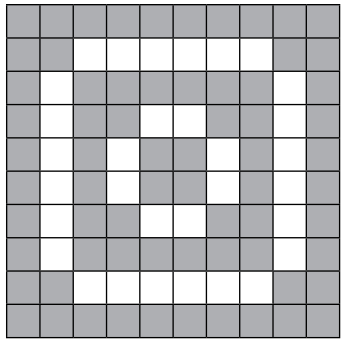

_____

4.

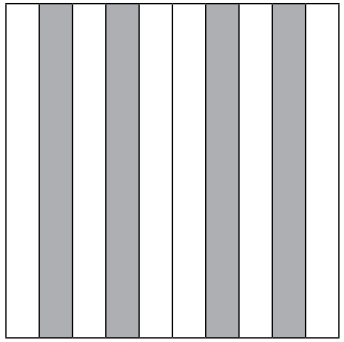

_____

5.

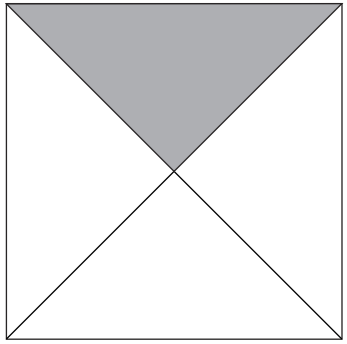

_____

6.

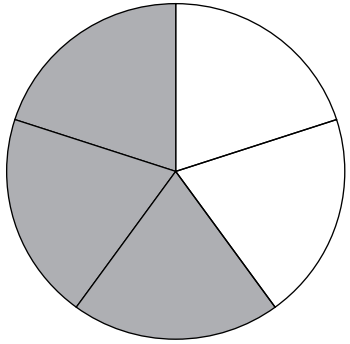

_____

Colour in each shape to represent the percentage shown.

7.

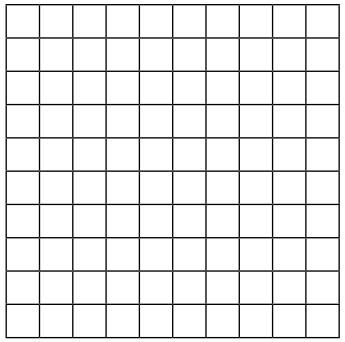

67%

8.

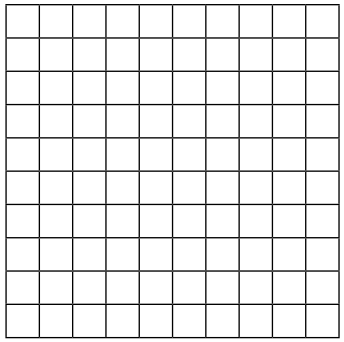

23%

9.

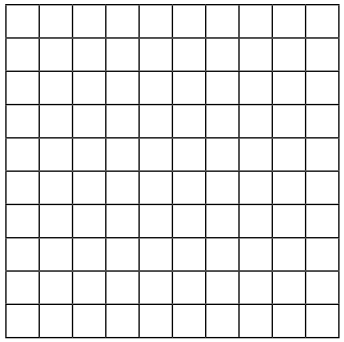

7%

10.

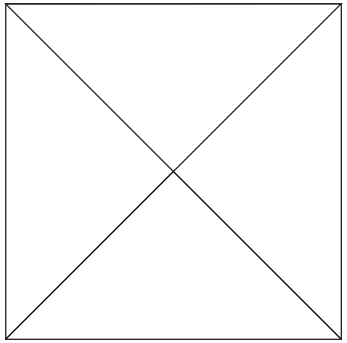

50%

11.

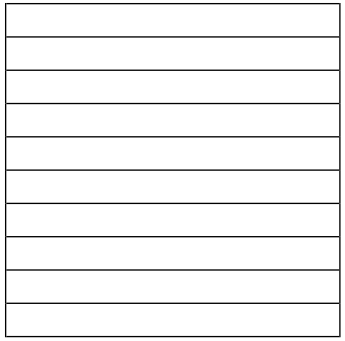

70%

12.

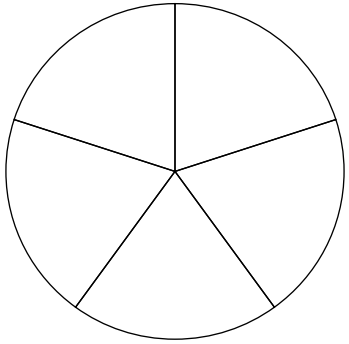

80%

Percentage Colouring **Answers**

I can recognise and write percentages.

What percentage of each shape is coloured in?

1.

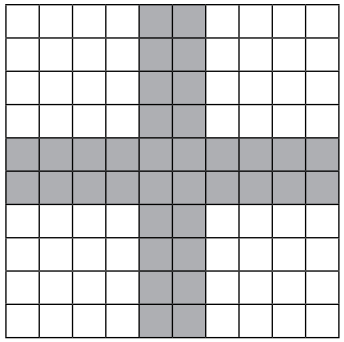

36%

2.

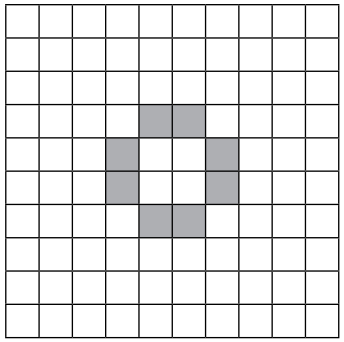

8%

3.

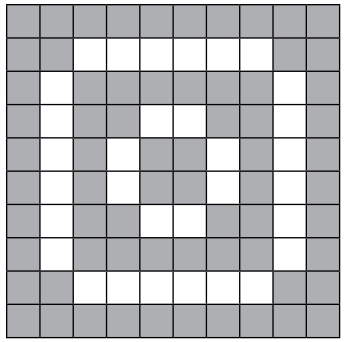

68%

4.

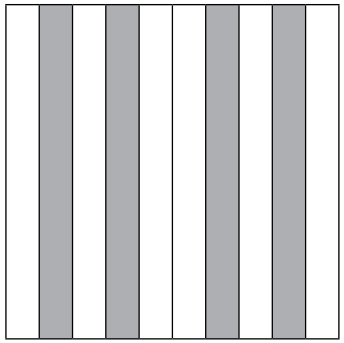

40%

5.

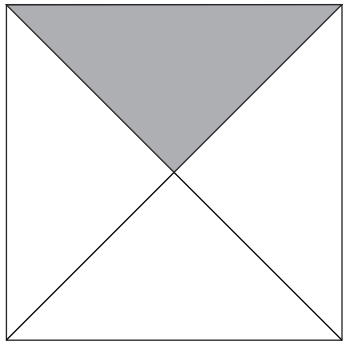

25%

6.

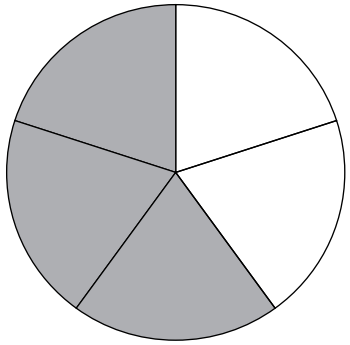

60%

Colour in each shape to represent the percentage shown.

7.

67 of the squares should be coloured in

8.

23 of the squares should be coloured in

9.

7 of the squares should be coloured in

10.

2 of the squares should be coloured in

11.

7 of the rectangles should be coloured in

12.

4 of the pieces should be coloured in

Percentage Colouring

I can recognise and write percentages.

What percentage of each shape is coloured in?

1.

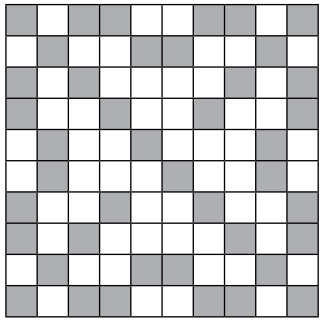

_____

2.

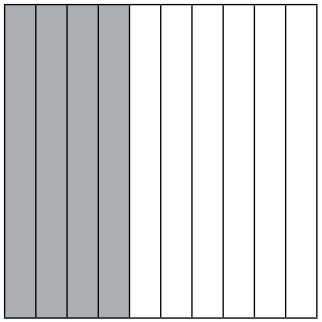

_____

3.

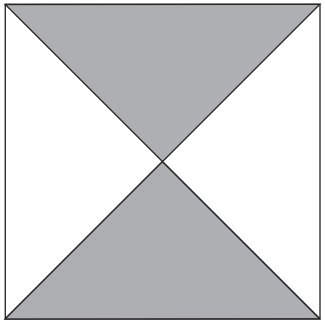

_____

4.

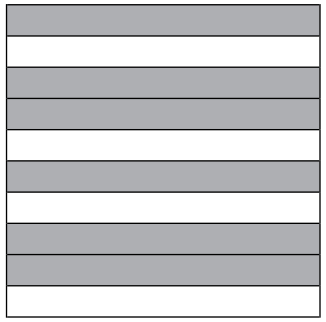

_____

5.

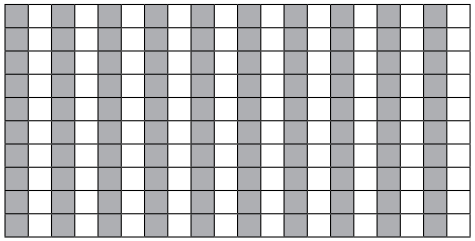

_____

6.

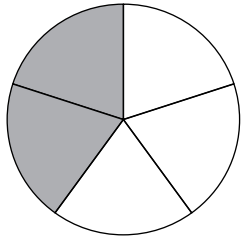

_____

Colour in each shape to represent the percentage shown.

7.

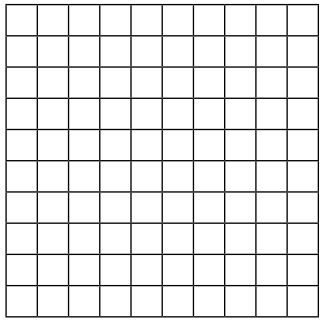

9%

8.

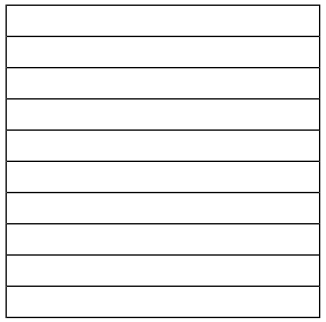

80%

9.

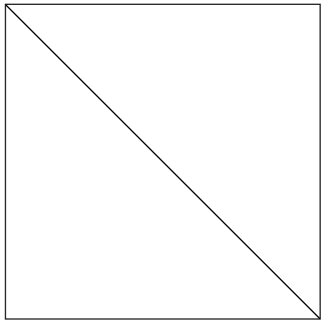

50%

10.

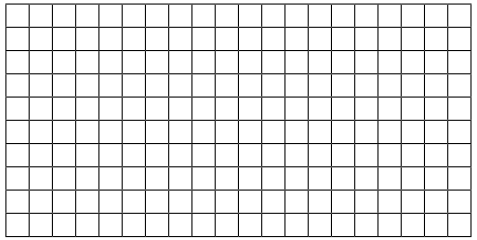

32%

11.

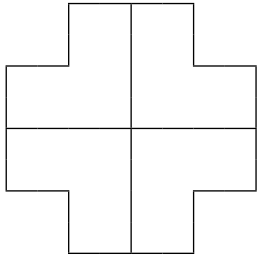

75%

12.

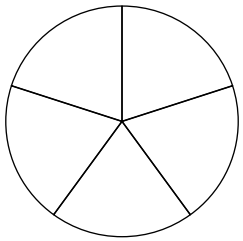

60%

Percentage Colouring **Answers**

I can recognise and write percentages.

What percentage of each shape is coloured in?

1.

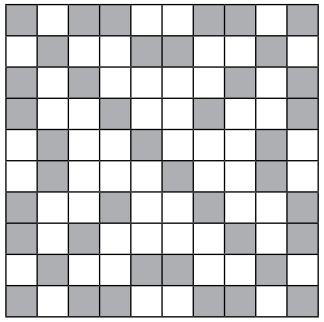

42%

2.

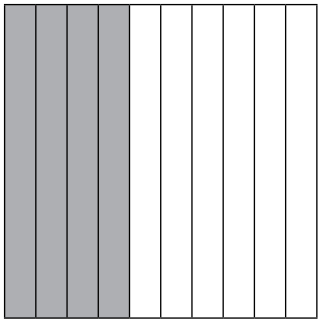

40%

3.

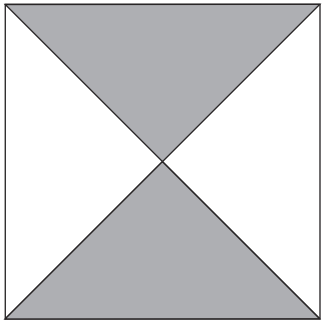

50%

4.

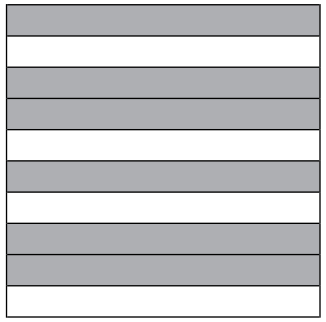

60%

5.

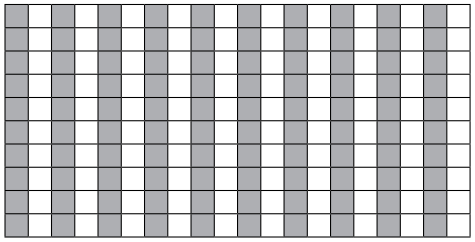

50%

6.

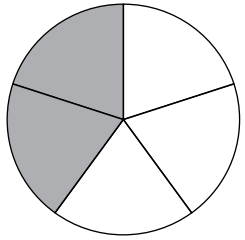

40%

Colour in each shape to represent the percentage shown.

7.

9 of the squares should be coloured in

8.

8 of the rectangles should be coloured in

9.

1 of the triangles should be coloured in

10.

64 of the squares should be coloured in

11.

3 of the pieces should be coloured in

12.

3 of the pieces should be coloured in