What is area?

Area is the size of a surface.

For each pair of shapes, circle the shape with the greater area.

a)

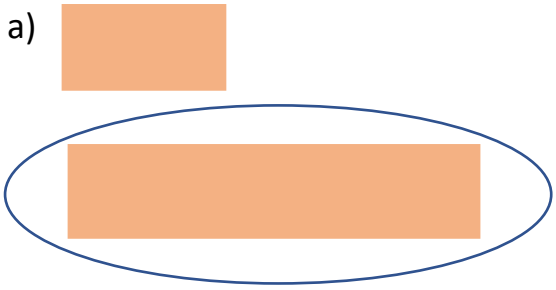

b)

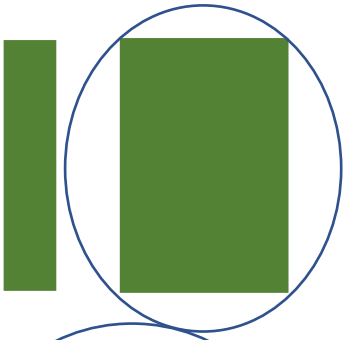

c)

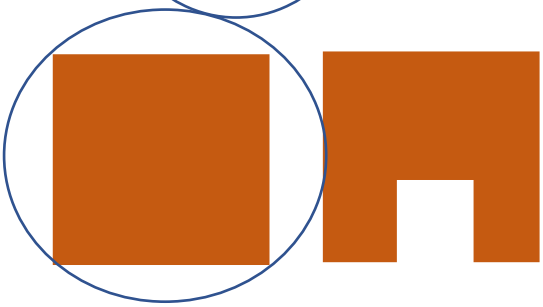

d)

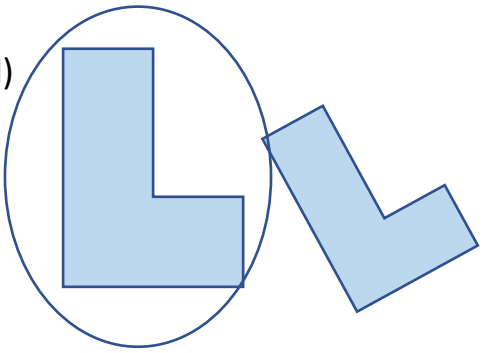

Amy draws this shape.

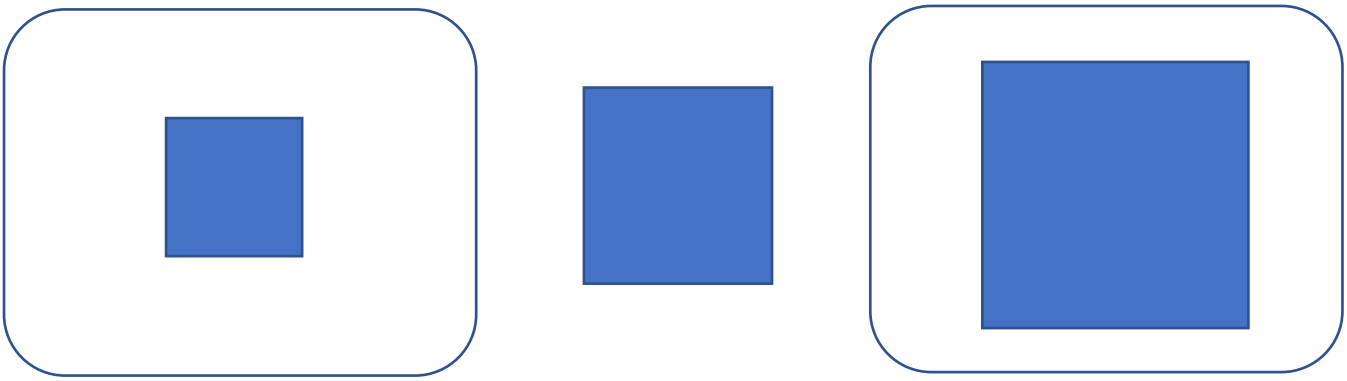

a) To the left, draw the same shape with a smaller area.
b) To the right, draw the same shape with a greater area.

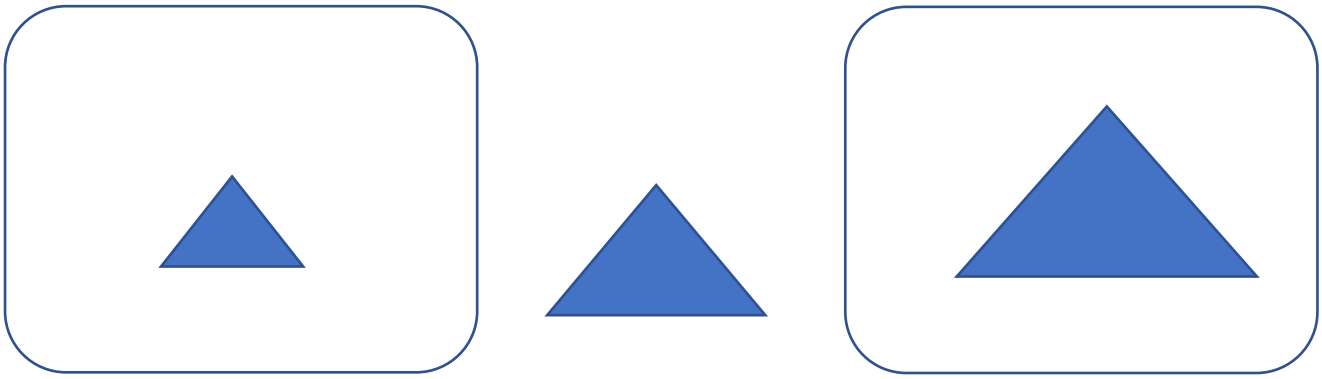

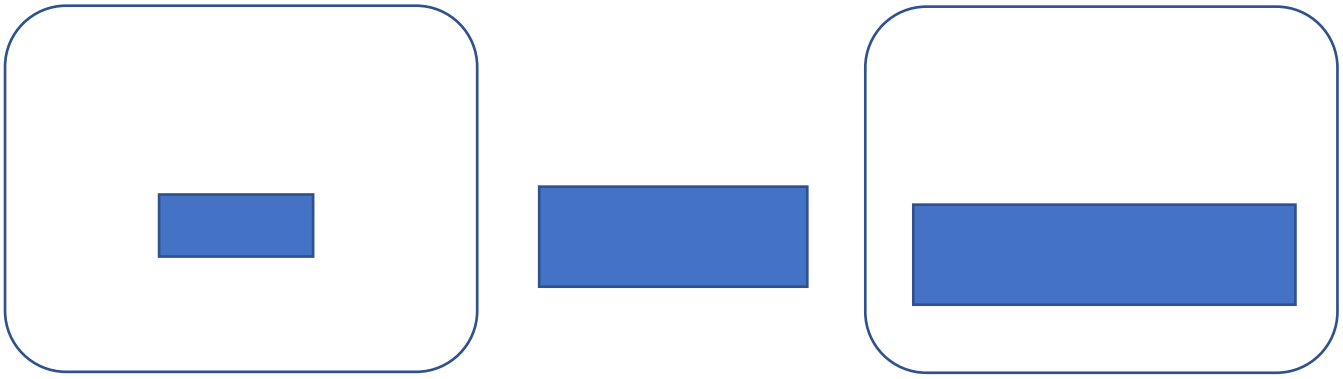

Do the same again with the following shapes: