Analogue to Digital – 12 Hour

5a.

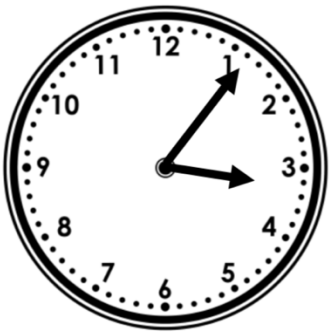

Convert this to digital time.

:

VF

Analogue to Digital – 12 Hour

5b.

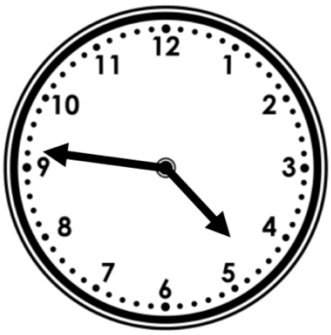

Convert this to digital time.

:

VF

6a. Draw the hands on the clock face to represent the digital time.

09:24

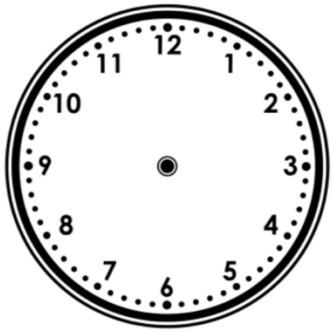

VF

6b. Draw the hands on the clock face to represent the digital time.

11:36

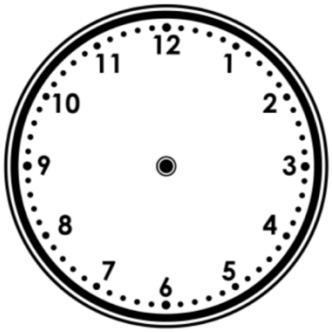

VF

7a.

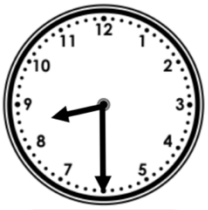

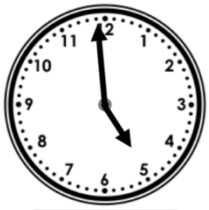

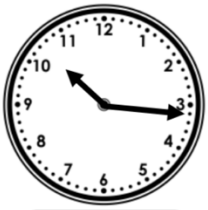

Convert these am times to digital and order them from earliest to latest.

:

:

:

VF

7b.

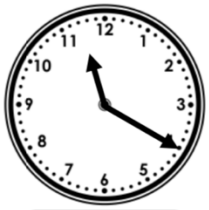

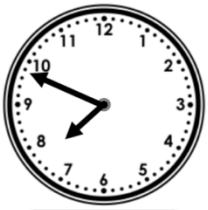

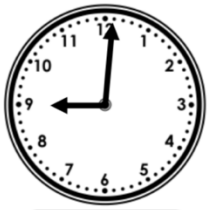

Convert these pm times to digital and order them from latest to earliest.

:

:

:

VF

8a.

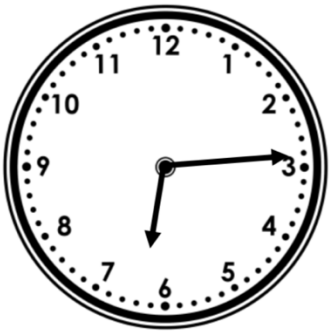

What would the digital time be if it was 12 minutes later than the time shown on the clock?

:

VF

8b.

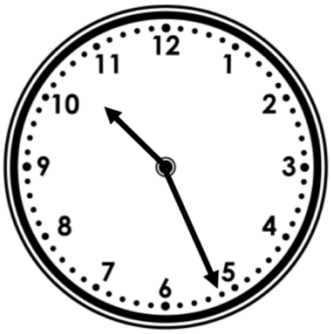

What would the digital time be if it was 16 minutes earlier than the time shown on the clock?

:

VF