Position in the first quadrant

1

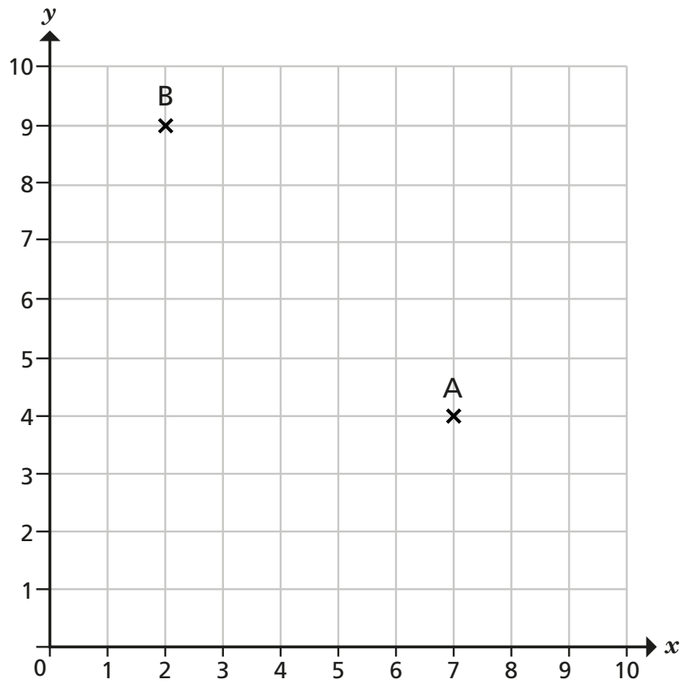

Two points have been plotted on the coordinate grid.

a)

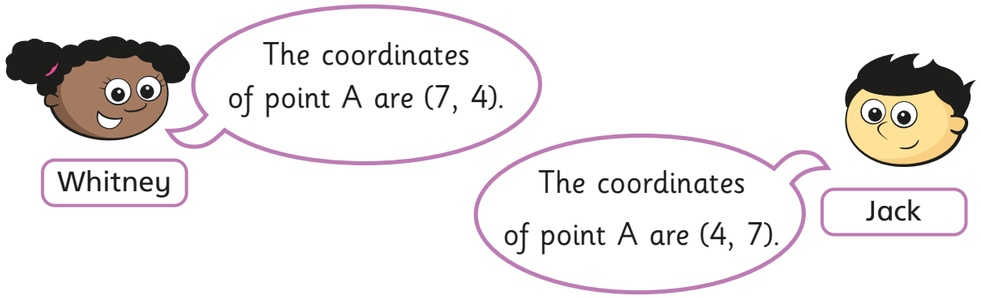

Whitney and Jack are working out the coordinates of point A.

Who do you agree with? Whitney

Talk about it with a partner.

b) Write the coordinates of point B. (2 , 9)

2

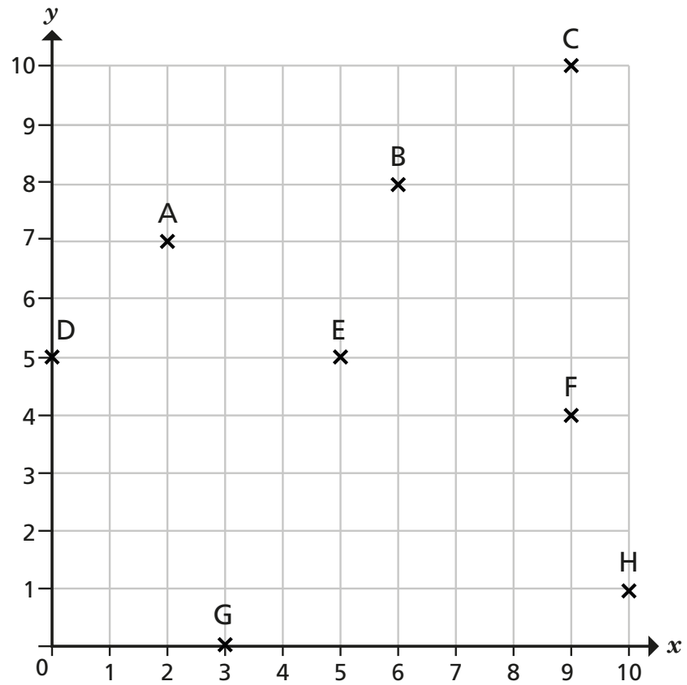

Eight points have been plotted on the coordinate grid.

a) Write the coordinates of each point.

A (2 , 7)

B (6 , 8)

C (9 , 10)

D (0 , 5)

E (5 , 5)

F (9 , 4)

G (3 , 0)

H (10 , 1)

b) Which two points have the same x coordinate? C and F

c) Which two points have the same y coordinate? D and E

© White Rose Maths 2020

3

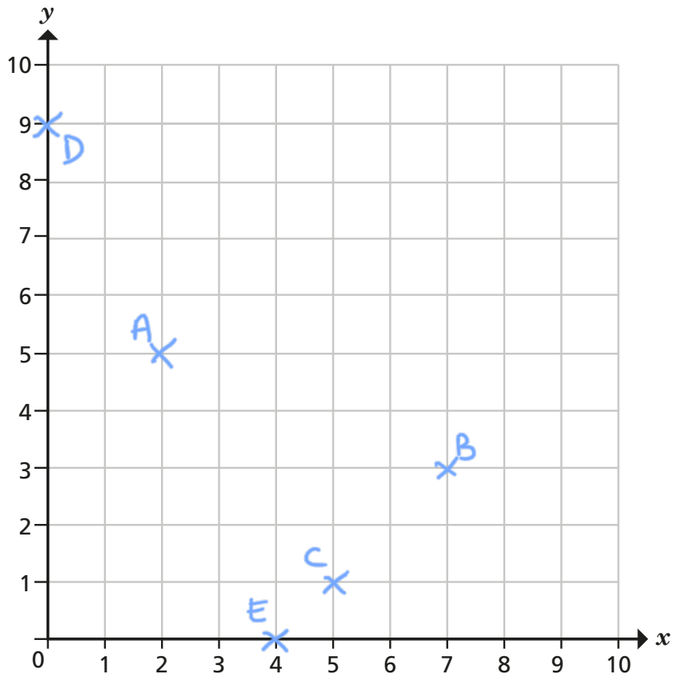

Plot the points on the coordinate grid.

A (2, 5)

B (7, 3)

C (5, 1)

D (0, 9)

E (4, 0)

4

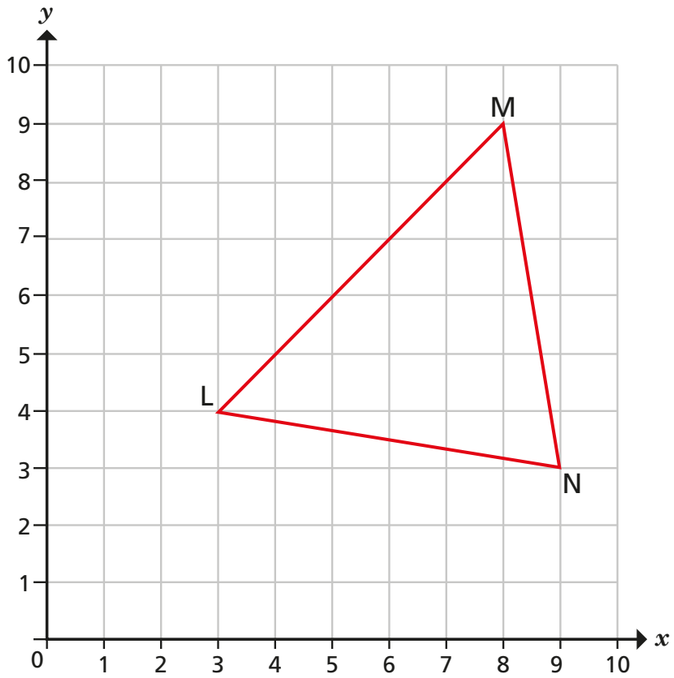

A triangle has been drawn on the coordinate grid.

Write the coordinates of each vertex of the triangle.

L (3 , 4) M (8 , 9) N (9 , 3)

5 Annie and Ron are working out the coordinates of point P.

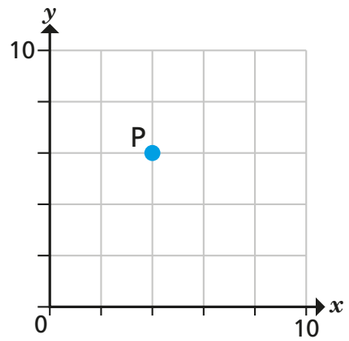

Here are there answers.

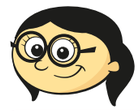

Annie

(2, 3)

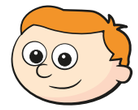

Ron

(4, 6)

Who do you agree with? Ron

What mistake has the other person made?

6

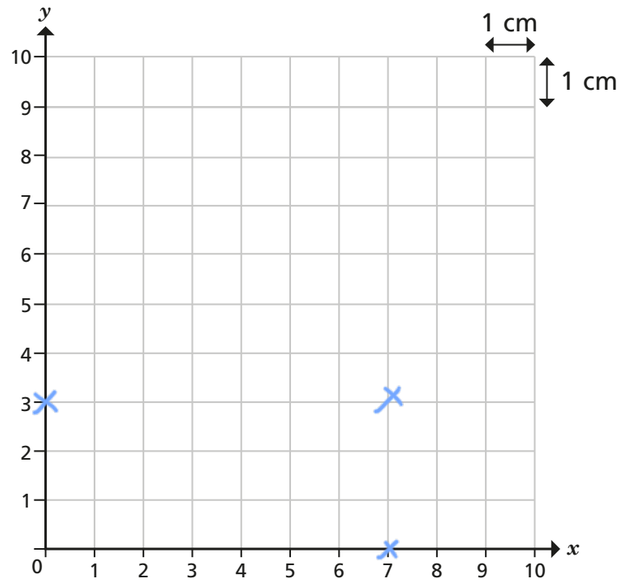

A coordinate grid has been drawn on a page of centimetre squares.

a) The coordinates of three vertices of a rectangle are (0, 3), (7, 3) and (7, 0).

What are the coordinates of the fourth vertex? (0 , 0)

b) Work out the area and perimeter of the rectangle.

area = 21 cm^2 perimeter = 20 cm

Compare answers with a partner.

© White Rose Maths 2020