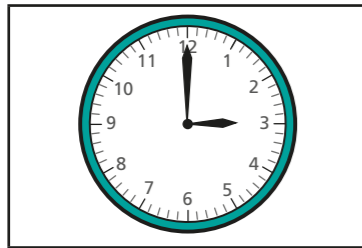
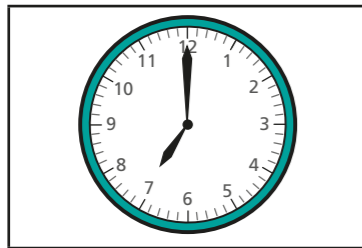


O'clock and half past

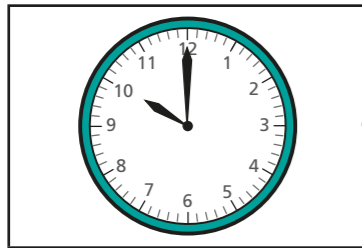
1 Match the clocks to the times.



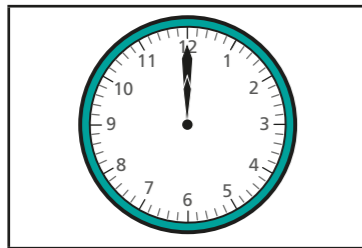
7 o'clock



3 o'clock



12 o'clock



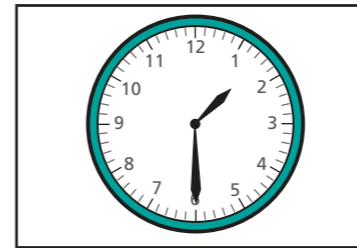
10 o'clock

Complete the sentence.

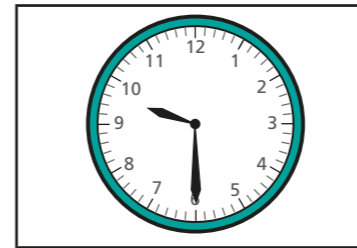
At o'clock, the minute hand points to

12

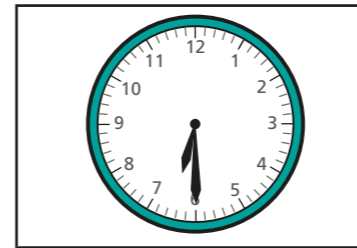
2 Match the clocks to the times.



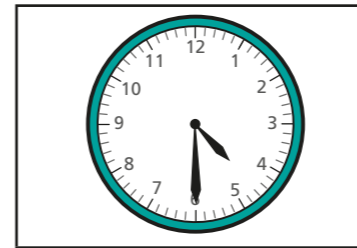
half past 4



half past 1



half past 9



half past 6

Complete the sentence.


At half past, the minute hand points to

6

- 3 Write the time shown on each clock.
Use the word bank to help you.

o'clock


half past




2 o'clock



half past 8

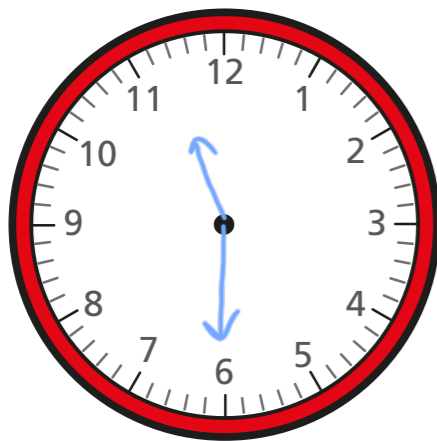


half past 5

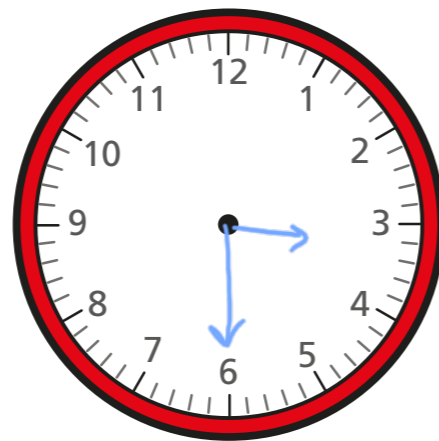


9 o'clock

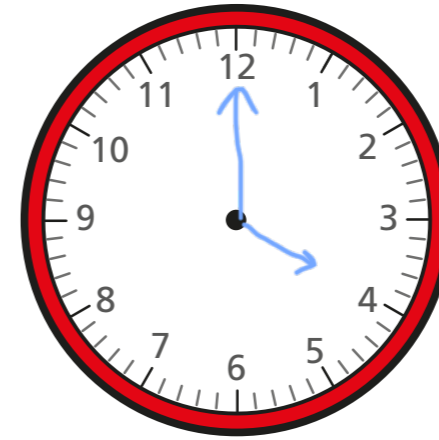
- 4 Draw hands to show the time on each clock.



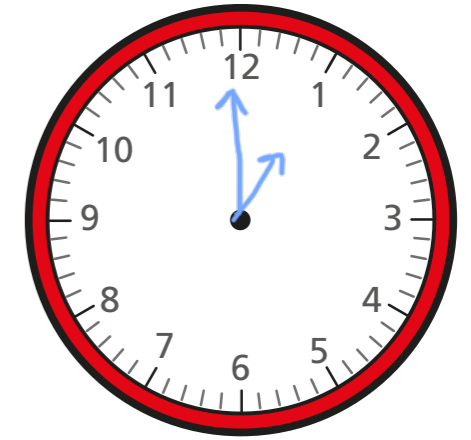
half past 11



half past 3



4 o'clock




1 o'clock

- 5 Circle to show whether each sentence is true or false.

a) The clock shows 6 o'clock.

true


false



b) The clock shows half past 10

true


false



c) The clock shows half past 12

true

false



Compare answers with a partner.