Shapes – same area

1

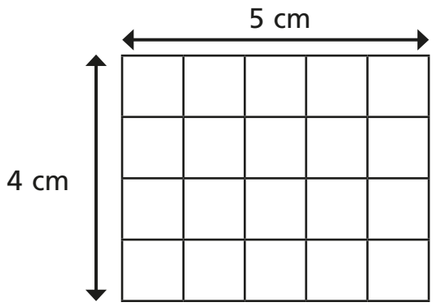

Use the diagram to help you complete the sentences.

The length of the rectangle is ☐ cm.

The width of the rectangle is ☐ cm.

The total number of squares in the rectangle is ☐

The area of the rectangle is ☐ cm^2

2 Work out the areas of the shapes. Each square represents 1 cm^2

a)

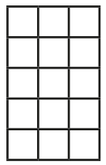

☐ cm^2

b)

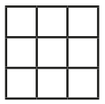

☐ cm^2

c)

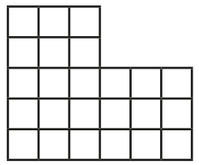

☐ cm^2

What do you notice?

3 Tick the shapes that have an area of 24 cm^2. Each square represents 1 cm^2

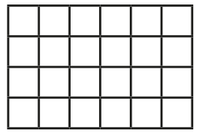

☐

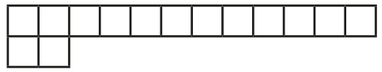

☐

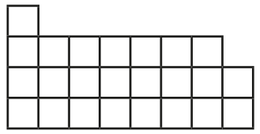

☐

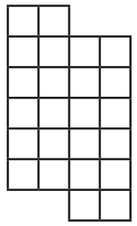

☐

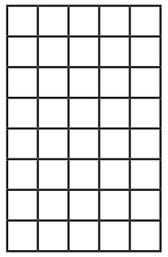

☐

4

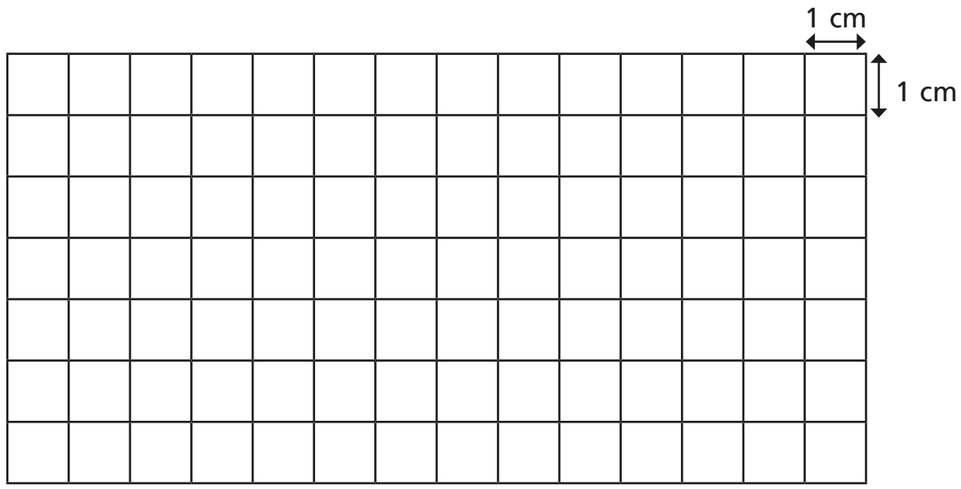

a) Draw two different rectangles that have an area of 8 cm^2

Label the side lengths of your rectangles.

b) Write the factors of 8 _____

What do you notice? Talk about it with a partner.

© White Rose Maths 2019

5

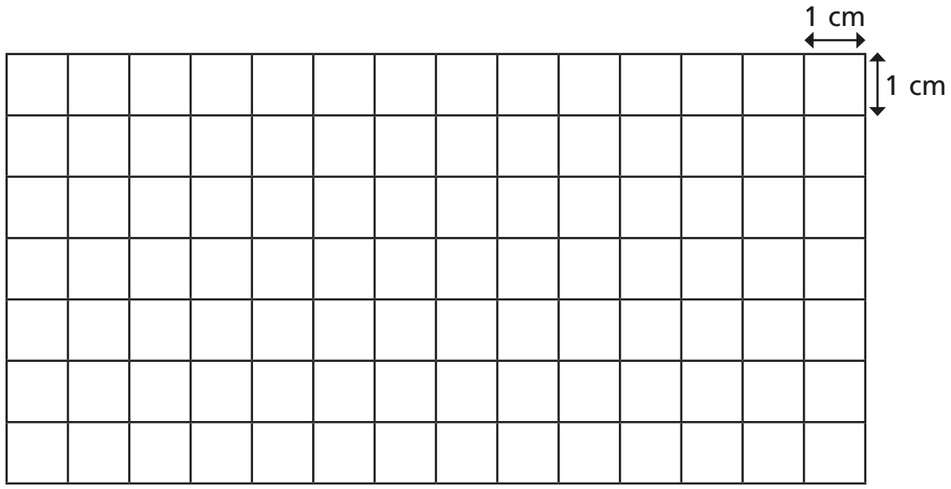

Draw two different rectilinear shapes that have an area of 12 cm^2

Compare shapes with a partner.

6

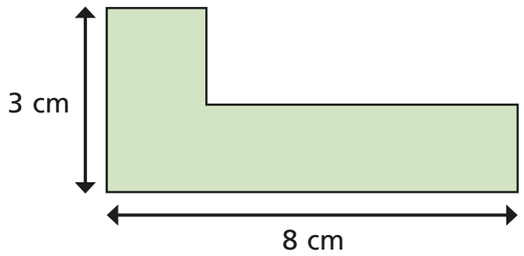

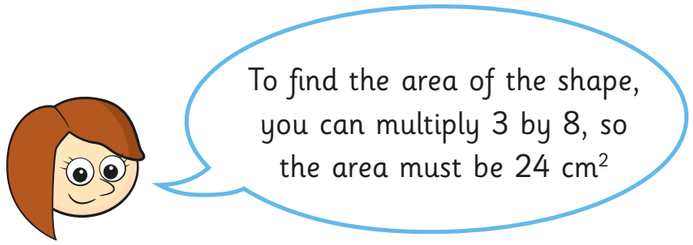

Rosie is finding the area of this shape.

Do you agree with Rosie? _____

Explain your answer.

_____

_____

7

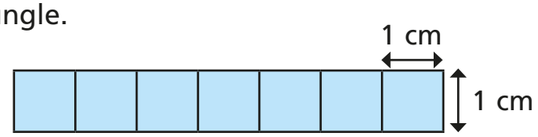

Here is a rectangle.

a) Work out the area of the rectangle. area = [ ] cm^2

b)

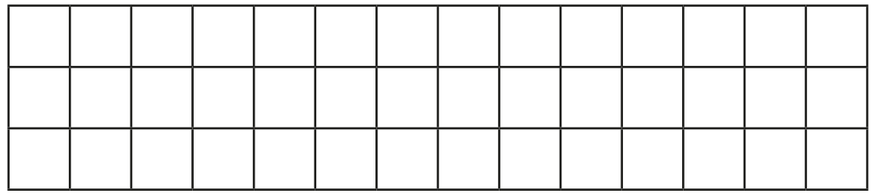

Draw a different rectilinear shape that has the same area.

Compare answers with a partner.

8

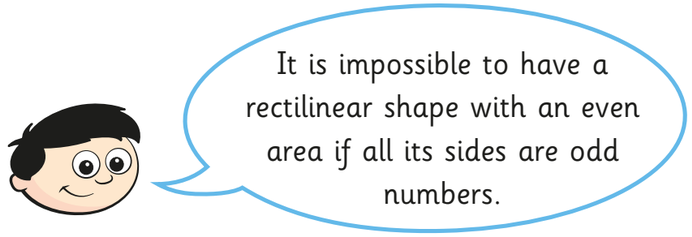

Investigate Dexter's statement to see if it is true.

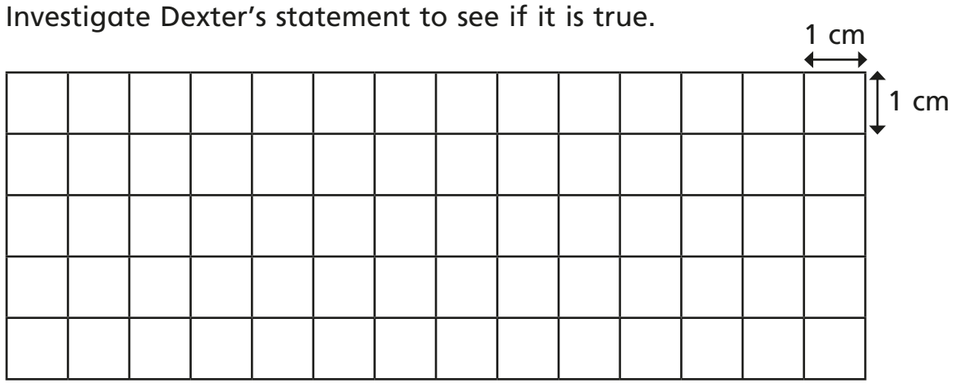

Compare your findings with a partner.

© White Rose Maths 2019