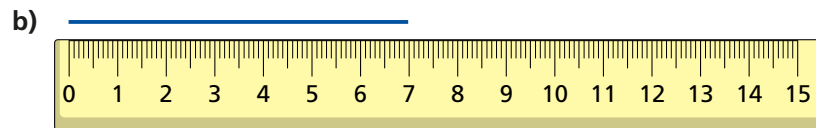
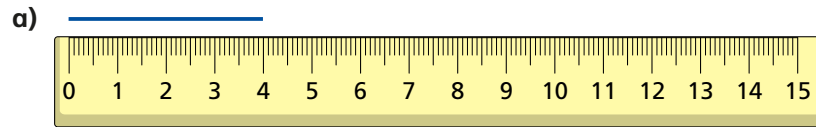

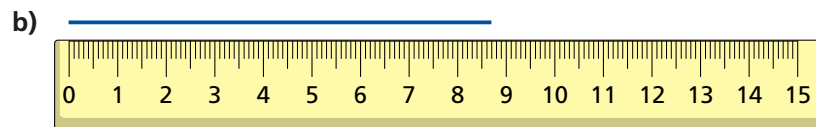
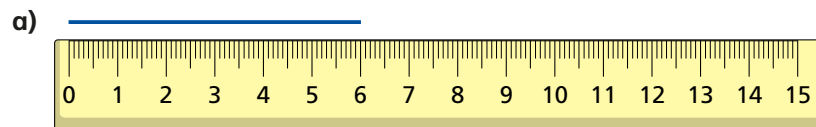


1 What is the length of each line?



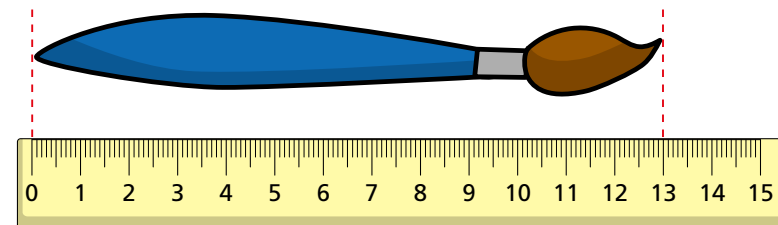
2 Write the length of each line to the nearest millimetre.



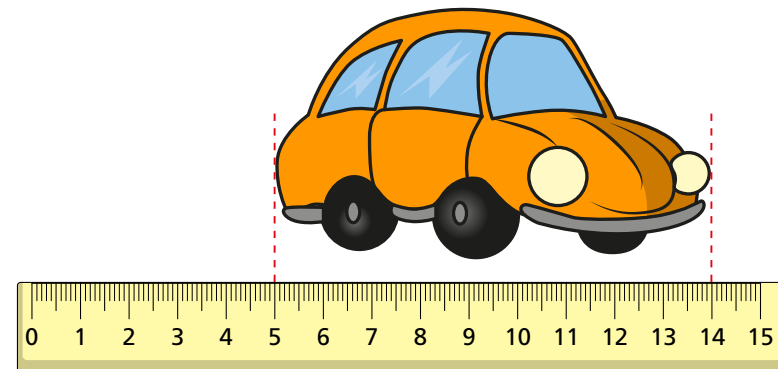
3 Use a ruler to draw lines of these lengths.


- a) 5 cm b) 75 mm c) 42 mm

4 How long is the paintbrush?



5 How long is the toy car?

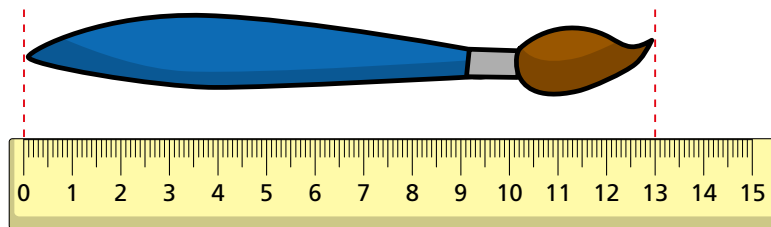




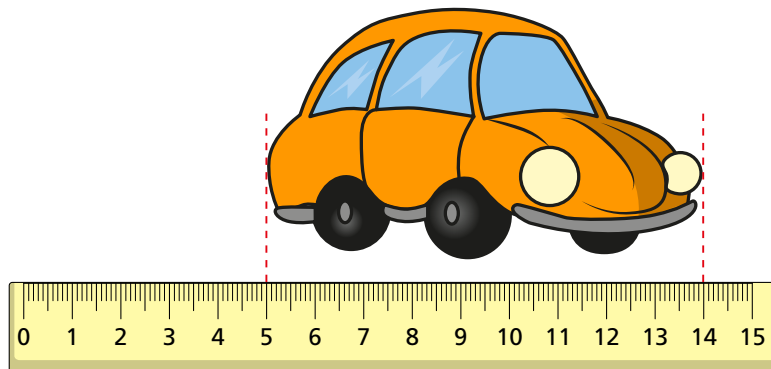
3 Use a ruler to draw lines of these lengths.

- a) 5 cm b) 75 mm c) 42 mm


4 How long is the paintbrush?



5 How long is the toy car?



6 How tall is the baby giraffe?



7 Which is the most sensible estimate for the height of a classroom door?

20 cm

2 m

20 m

8 Find items in the classroom that are the following lengths.

Write your answers in the table.

Less than 10 cm long	Between 10 cm and 1 m long	More than 1 m tall

Compare with a partner.

