Subtract with 2-digit numbers (2)

1

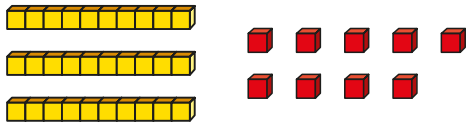

a) What number is represented?

Subtract 12

What number is left?

b)

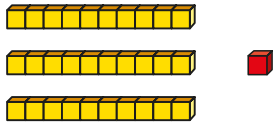

What number is represented?

Subtract 12

What number is left?

What is the same about your answers?

What is different?

2 Use base 10 to work out the subtractions.

a) 23 – 6

b) 33 – 7

c) 33 – 17

d) 45 – 26

e) 63 – 35

f) 82 – 24

3 Tommy is working out 43 – 5

		T	O
		~~4~~ 3	13
	–		5
		3	8

Talk about Tommy's method with a partner.

4 Complete the subtractions.

a)

	T	O	
	2	3	
–		6	

b)

	T	O	
	3	3	
–		7	

c)

	T	O	
	3	3	
–	1	7	

d)

	T	O	
	4	5	
–	2	6	

e)

	T	O	
	6	3	
–	3	5	

f)

	T	O	
	8	2	
–	2	4	

© White Rose Maths 2019

3 Tommy is working out 43 – 5

		T	O	
		$^{3}\cancel{4}$	$^{1}3$	
	–		5	
		3	8	

Talk about Tommy's method with a partner.

4 Complete the subtractions.

a)

		T	O	
		2	3	
	–		6	

b)

		T	O	
		3	3	
	–		7	

c)

		T	O	
		3	3	
	–	1	7	

d)

		T	O	
		4	5	
	–	2	6	

e)

		T	O	
		6	3	
	–	3	5	

f)

		T	O	
		8	2	
	–	2	4	

5 Dexter has 33 bricks.

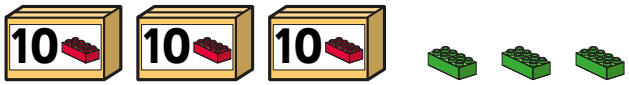

Rosie has 19 bricks.

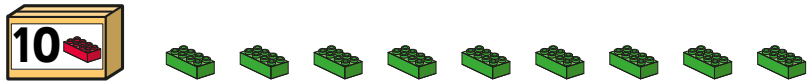

a) How many bricks do Dexter and Rosie have altogether?

b) How many more bricks does Dexter have than Rosie?

© White Rose Maths 2019