Tuesday 23rd June Challenge with Answers

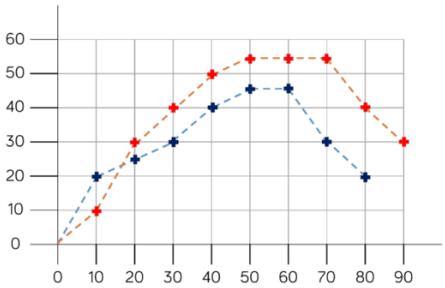

What could this graph be showing?

Label the horizontal and vertical axes to show this.

Is there more than one way to label the axes?

Possible response:

This graph shows the height of two drones and the time they were in the air.

For example:

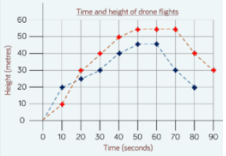

The graph below shows some of Mr Woolley's journeys.

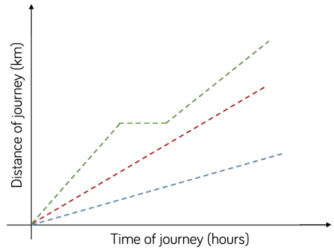

What is the same and what is different about each of these journeys?

What might have happened during the green journey?

Possible responses:

All the journeys were nearly the same length of time.

The journeys were all different distances.

The red and blue journey were travelling at constant speeds but red was travelling quicker than blue.

During the green journey, Mr Woolley might have been stuck in traffic or have stopped for a rest.

3

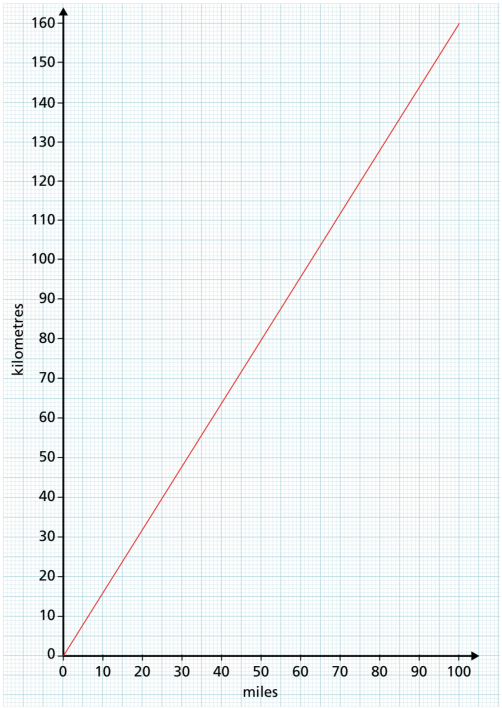

The graph shows the conversion between miles and kilometres.

a) How many kilometres are there in 45 miles? 71 km

b) How many miles are there in 128 kilometres? 80 miles

c)

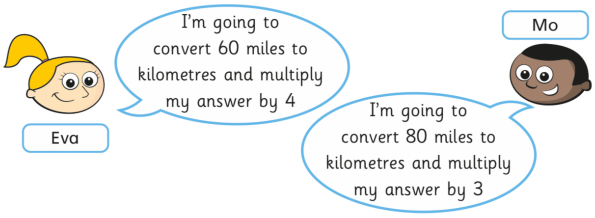

Mo and Eva want to know how far 240 miles is in kilometres.

Who will find the correct answer? Both

Explain why.

Convert 240 miles to kilometres.

384 km

d) A coach driver can drive a maximum of 400 miles in one day.

A coach driver is driving from Birmingham to Paris.

He gets a ferry from Dover in England to Calais in France.

In Dover he sees a sign.

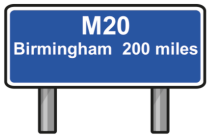

In Calais he sees a sign.

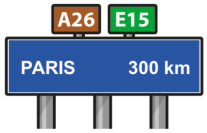

Is the coach driver allowed to drive from Birmingham to Paris in one day?

Yes