Flashback Friday

There are 16 flashback questions for you to try. The answers are on the end slides.

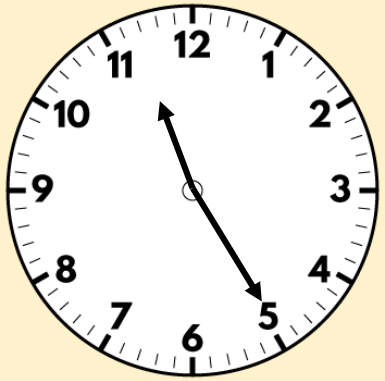

1) Complete the sentence.

____ centimetres = 1 metre

2)

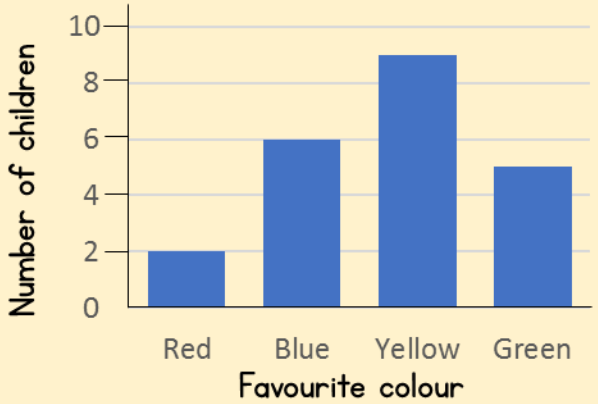

How many more children like yellow than red?

3) What is £3 more than 452 p?

4)

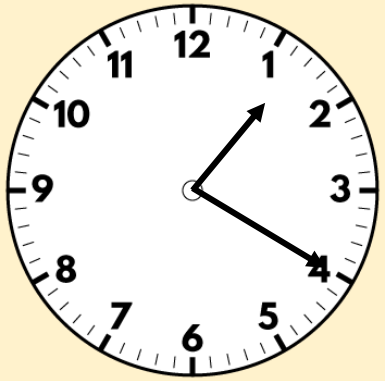

What is the value of the 5 digit in 325?

1) How many metres are equal to 300 centimetres?

2) Which unit of measurement would you use to measure the length of the classroom?

centimetres metres millimetres

3) Draw tally marks to show 21

4)

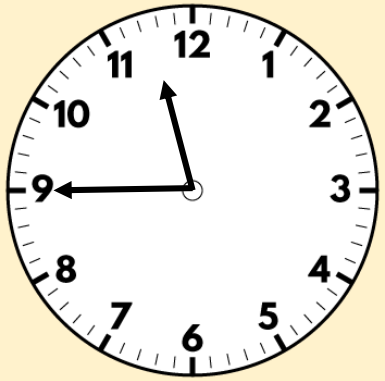

Calculate 345 + 472

1) Complete.

_____ millimetres = 4 centimetres

2) Which unit of measurement is best to measure the width of your fingernail?

centimetres metres millimetres

3) If one ● represents 8 people, what do 5 ● represent?

4)

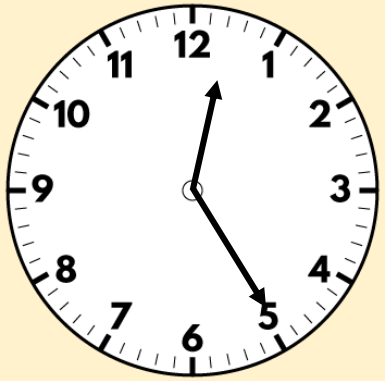

What is the product of 14 and 3?

1) Compare using < , > or =

30 mm ◯ 5 cm

2)

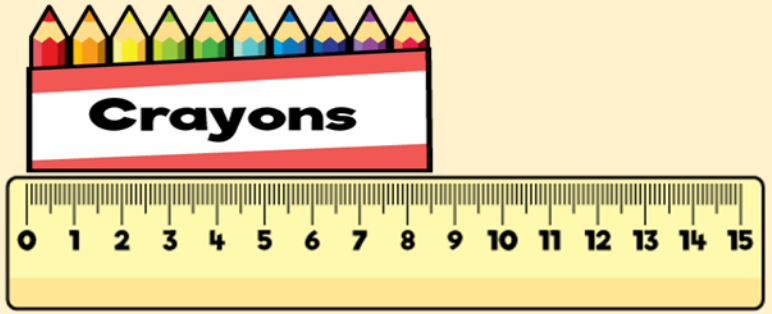

How long is the pack of crayons?

3) One ● represents 8 people.

Use the symbol to represent 40 people. ●●●●●

4)

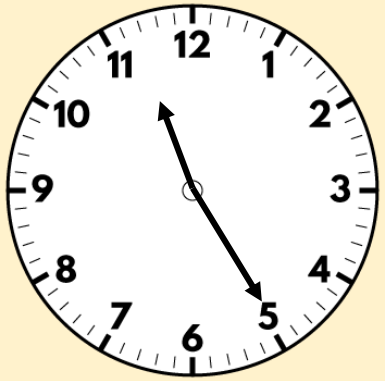

Write 251 in words.

1) Complete the sentence.

100 centimetres = 1 metre

2)

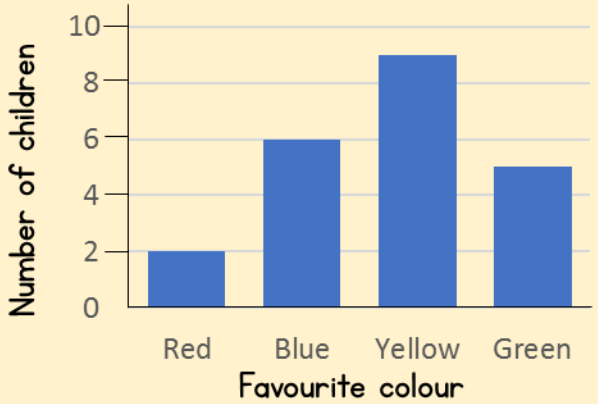

How many more children like yellow than red?

7 children

3) What is £3 more than 452 p? £7 and 52 p

4) What is the value of the 5 digit in 325? 5 ones

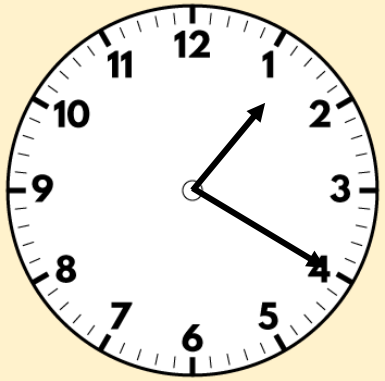

1) How many metres are equal to 300 centimetres? 3 metres

2) Which unit of measurement would you use to measure the length of the classroom?

centimetres **metres** millimetres

3) Draw tally marks to show 21 ~~||||~~ ~~||||~~ ~~||||~~ ~~||||~~ |

4)

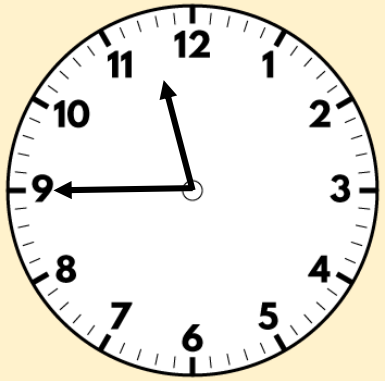

Calculate 345 + 472 817

1) Complete.

40 millimetres = 4 centimetres

2) Which unit of measurement is best to measure the width of your fingernail?

centimetres metres millimetres

3) If one ● represents 8 people, what do 5 ● represent?

40 people

4)

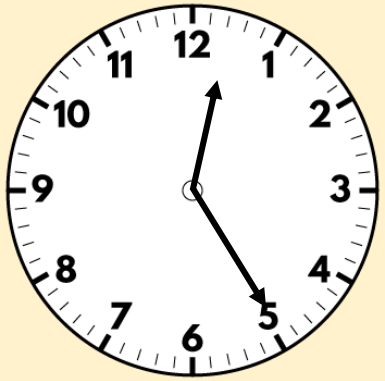

What is the product of 14 and 3? 42

1) Compare using < , > or =

30 mm < 5 cm

2)

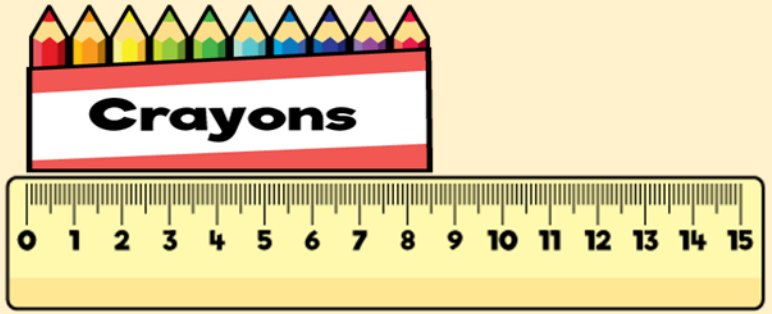

How long is the pack of crayons?

8 cm and 5 mm

3)

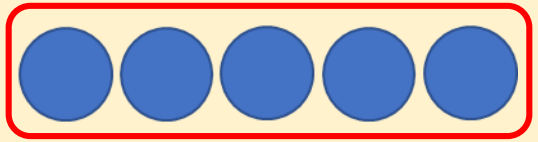

One ● represents 8 people.

Use the symbol to represent 40 people.

4) Write 251 in words. two hundred and fifty-one